QUELLE HEURE EST-IL ?

Nom: _____

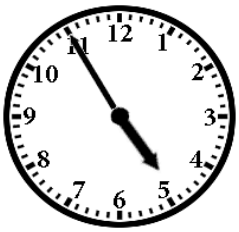

1. *Il est cinq heures moins cinq*

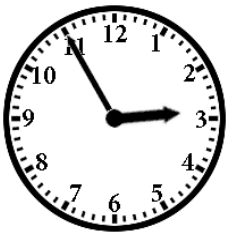

2

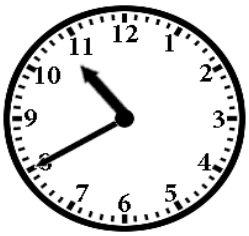

3

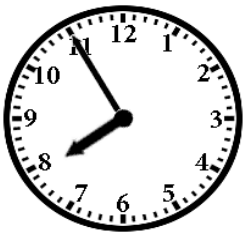

4

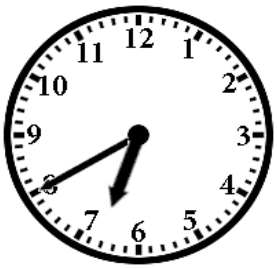

5

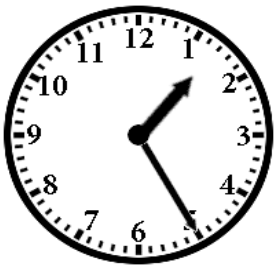

6

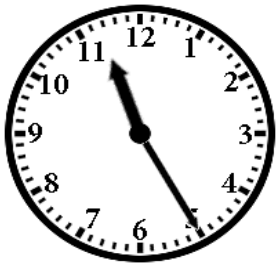

7

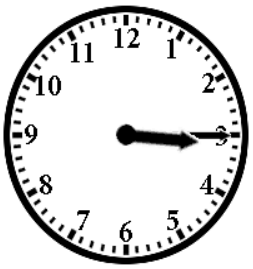

8

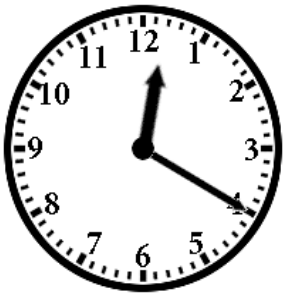

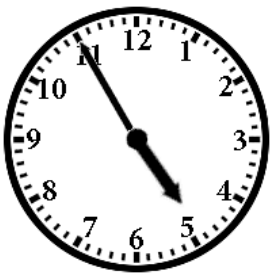

9

PM

10.

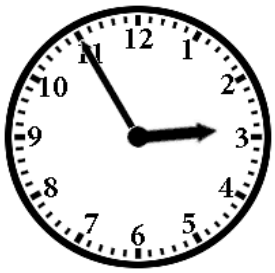

PM

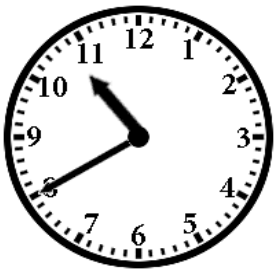

11

PM

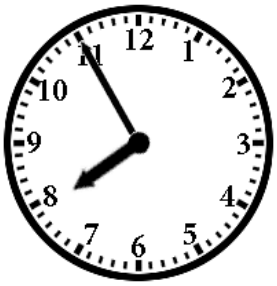

12

PM

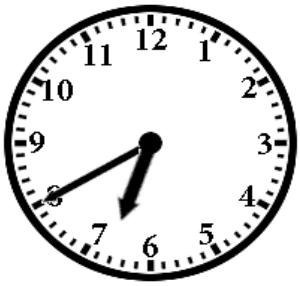

13

PM

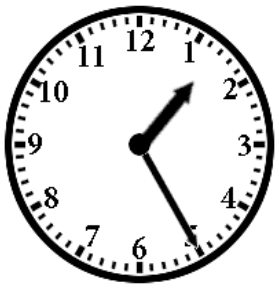

14

PM

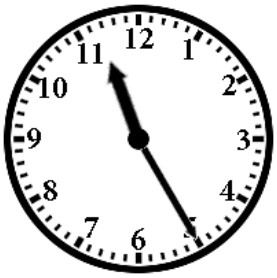

15

PM

16